wat komt erna? teken de oplossing.

1.

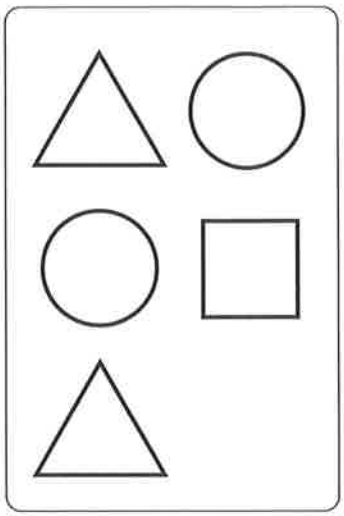

2.

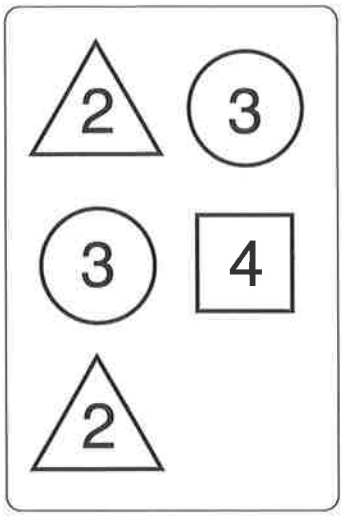

3.

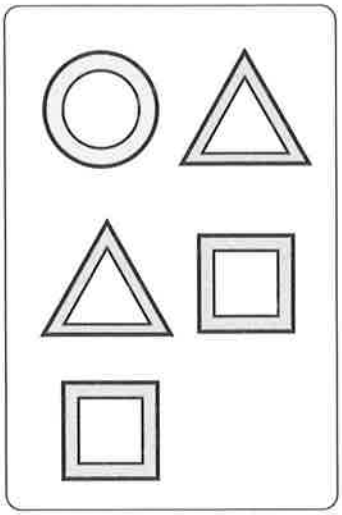

4.

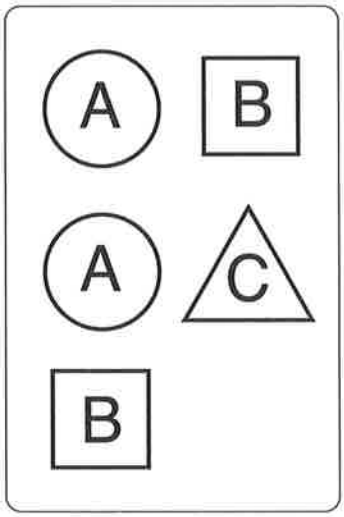

5.

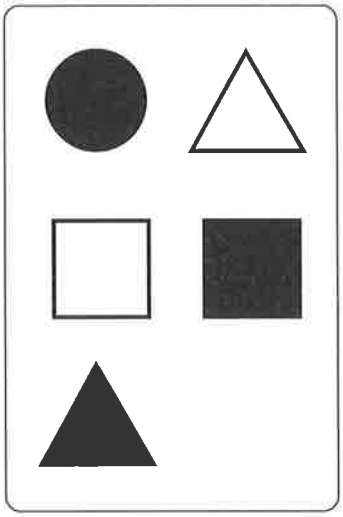

6.

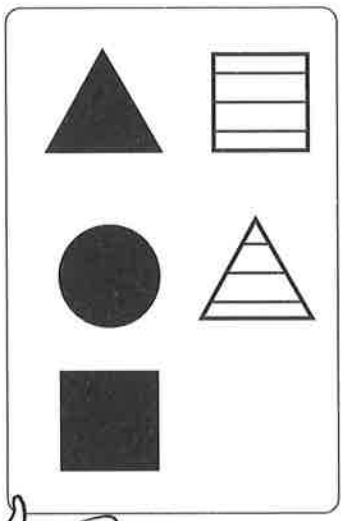

7.

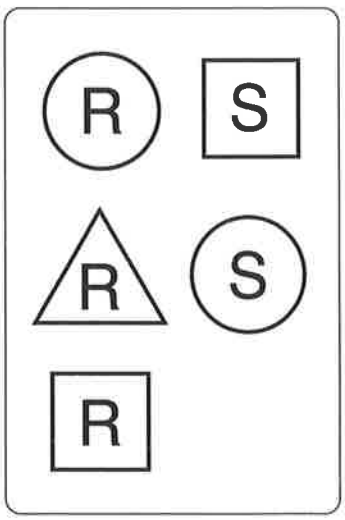

8.

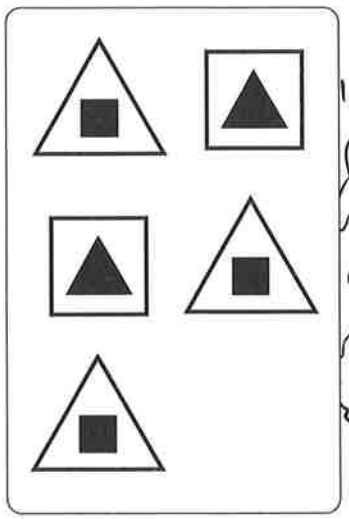

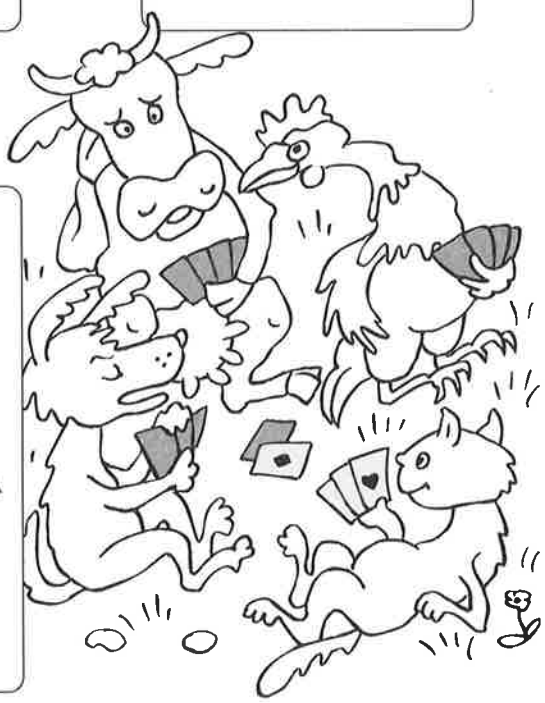

verdeel de figuren in 4 gelijke delen door rechte lijnen te tekenen.
gebruik je liniaal.

1.

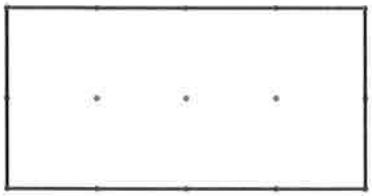

2.

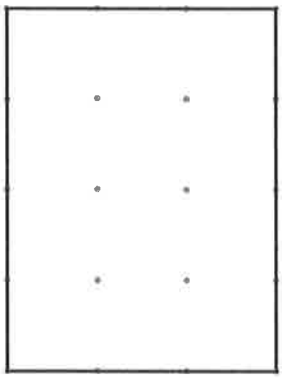

3.

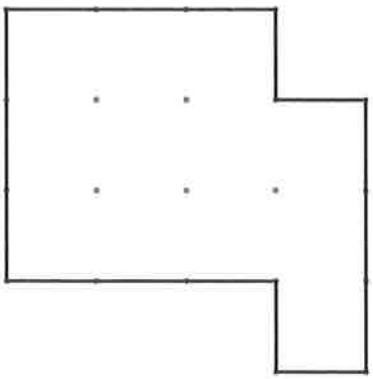

4.

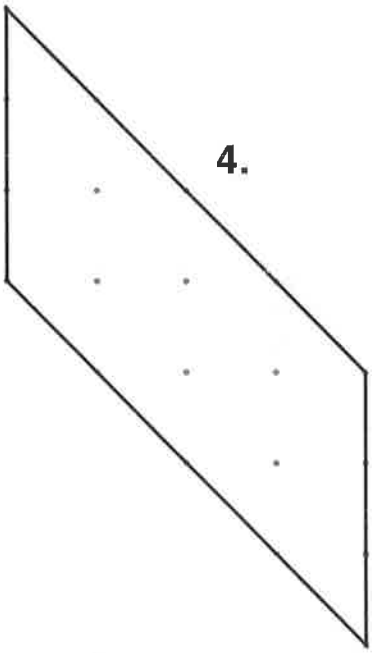

5.

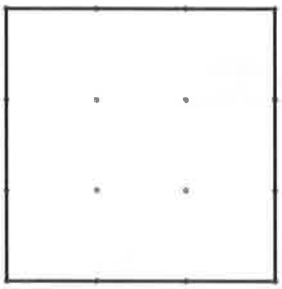

6.

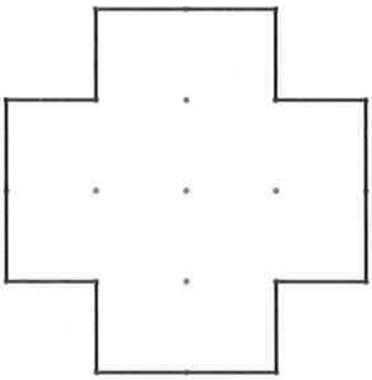

7.

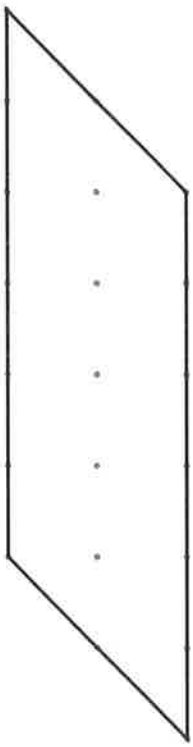

8.

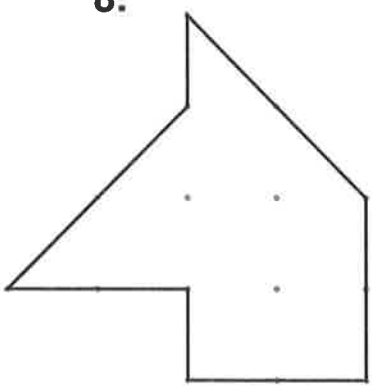

9.

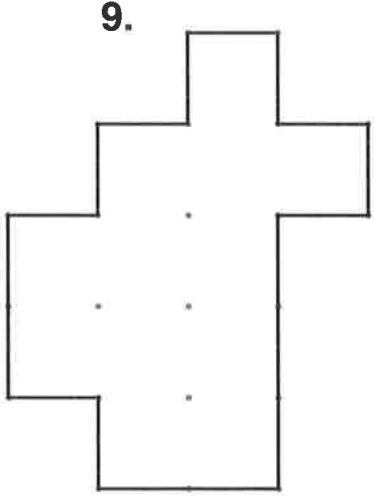

maak goede rekensommen. gebruik steeds getallen uit het vak.

1.

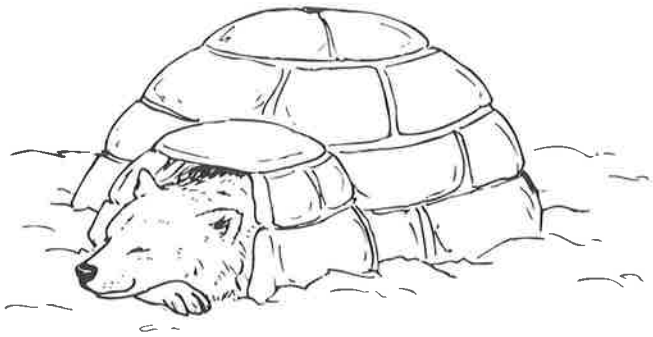

6	7	5
8	10	2

3 + ☐ = ☐

8 − ☐ = ☐

2.

9	8	5
10	7	6

☐ + 2 = ☐

☐ − 5 = ☐

3.

11	4	17
3	12	16

12 + ☐ = ☐

15 − ☐ = ☐

4.

15	6	8
16	11	13

☐ + 4 = ☐

☐ − 3 = ☐

5.

3	10	5	1
9	2	8	6

☐ + ☐ = 10

☐ − ☐ = 3

6.

10	4	6	3
14	11	5	1

☐ + ☐ = 15

☐ − ☐ = 4

7.

0	2	8	10	1
6	20	5	5	7

4 + ☐ + ☐ + ☐ = ☐

20 − ☐ − ☐ − ☐ = ☐

zoek op elk plaatje de fout. zet daar een kruis door.

1.

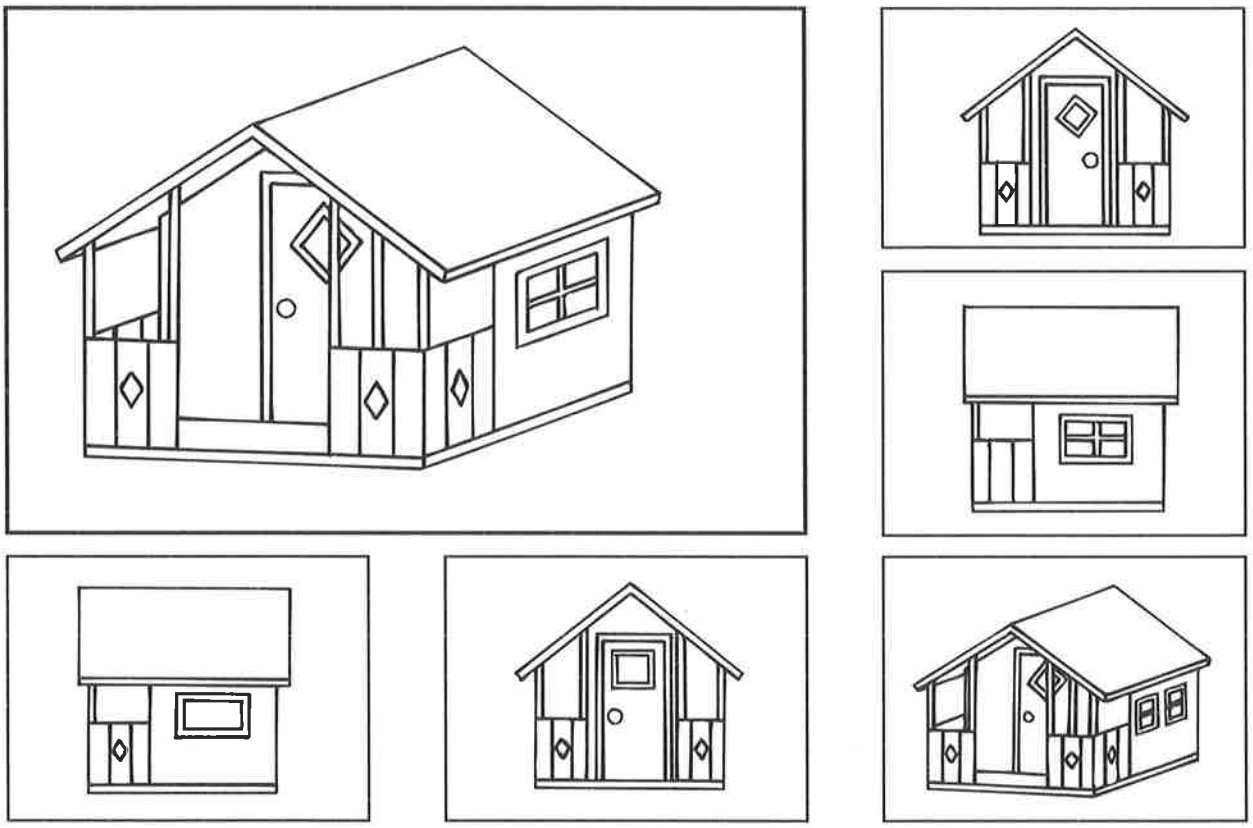

2.

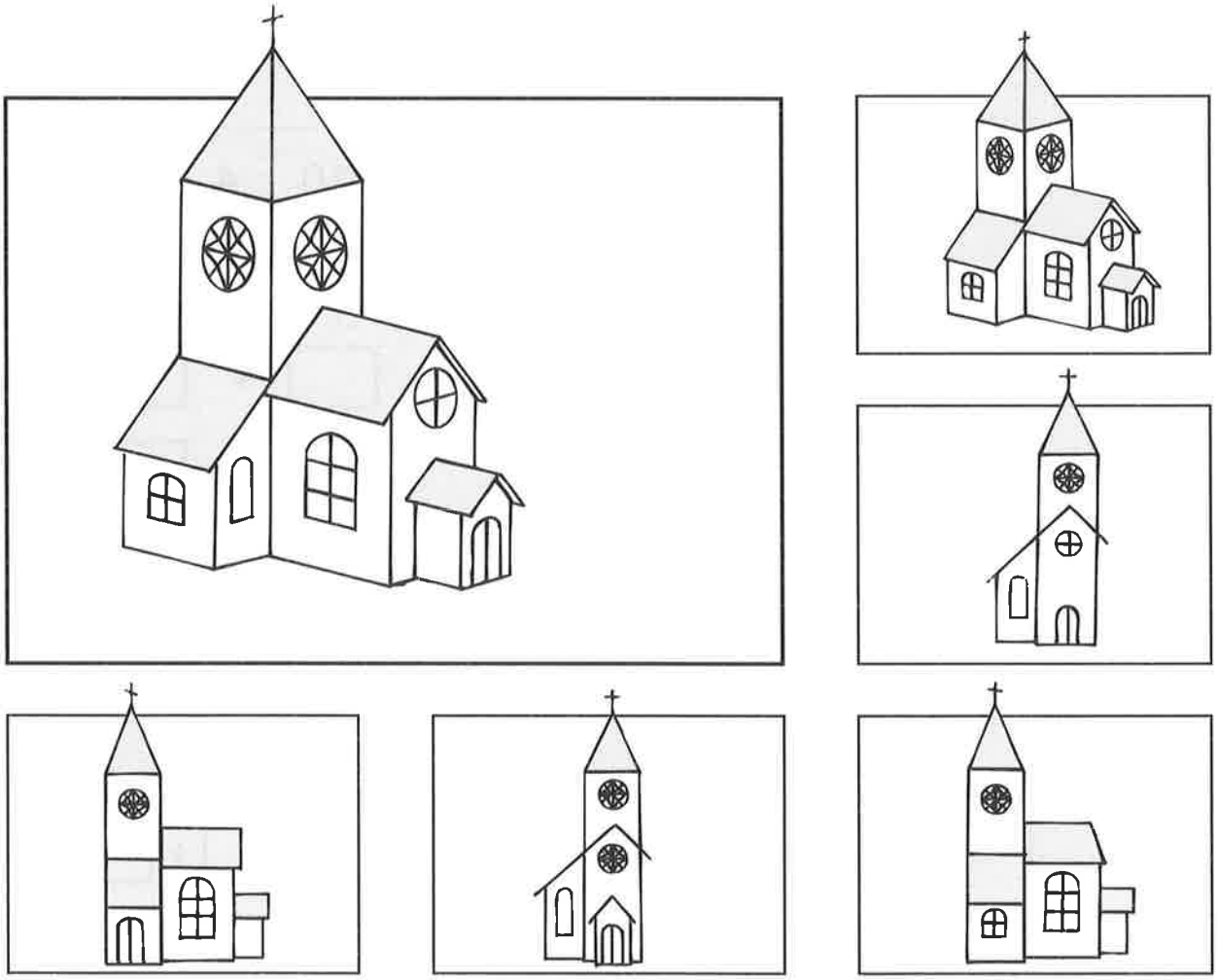

de som van elke rij is gelijk. gebruik alleen 1, 2, 3, 4 en 5.

a)

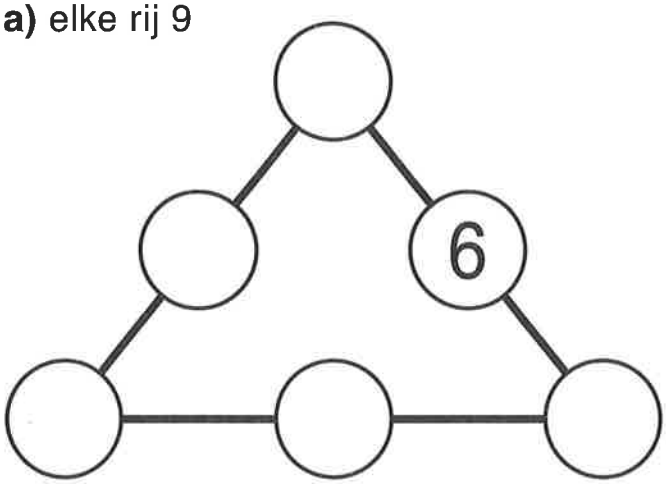

elke rij 9

b)

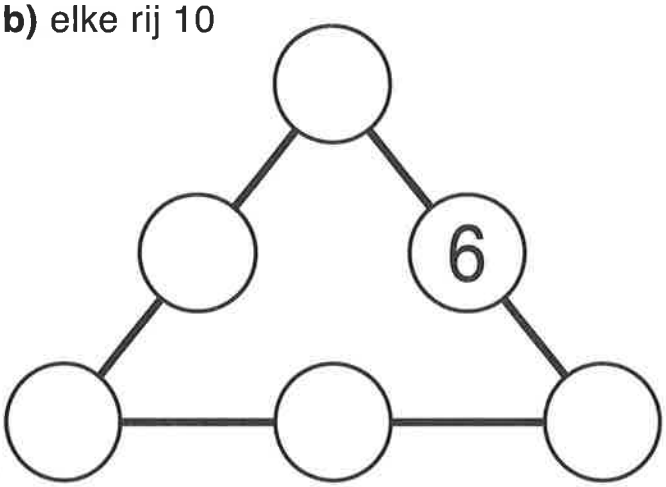

elke rij 10

c) elke rij 11

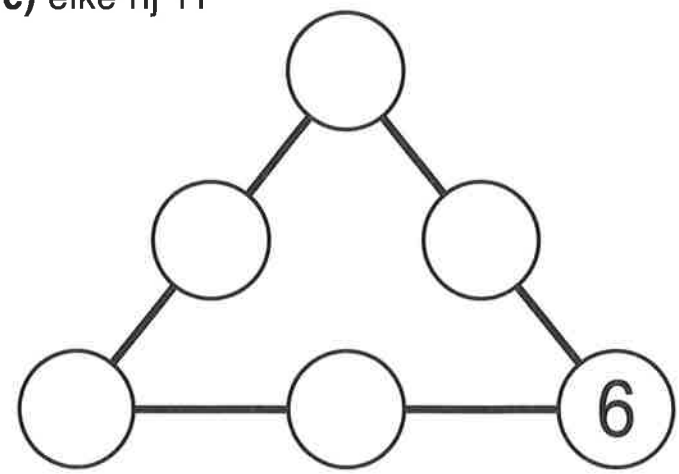

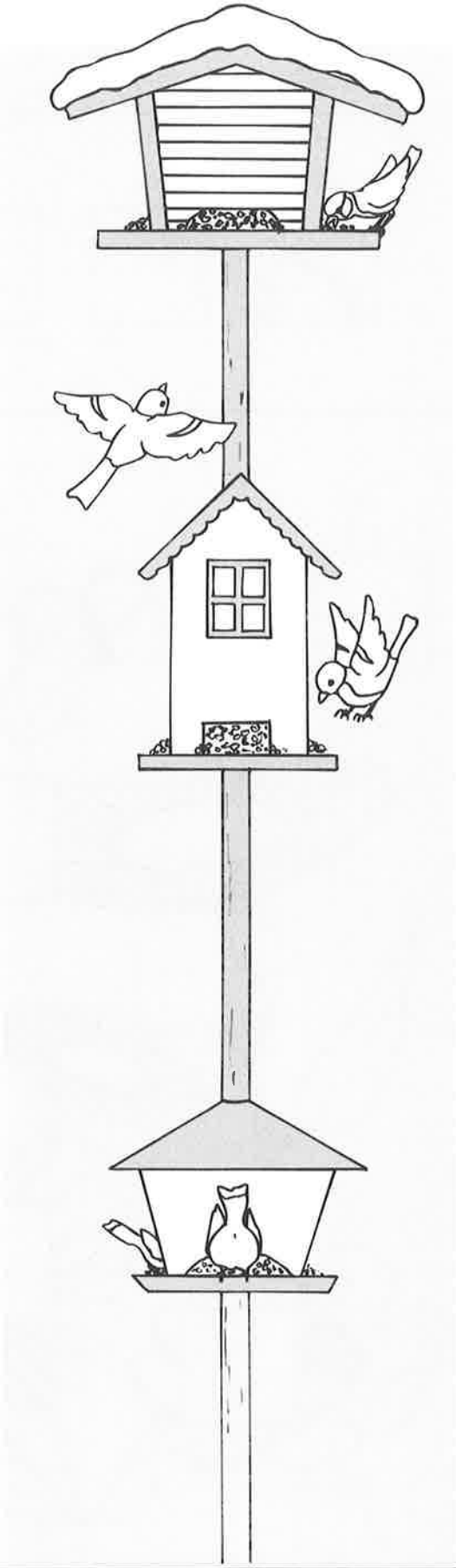

waar hoort elk stukje? schrijf de letter op de goede plaats.

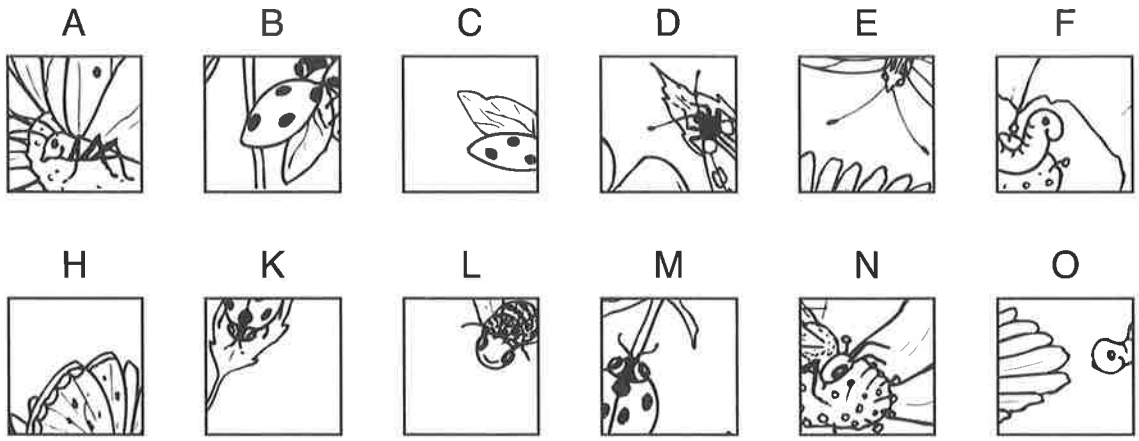

welk getal hoort bij welk figuurtje?

1.

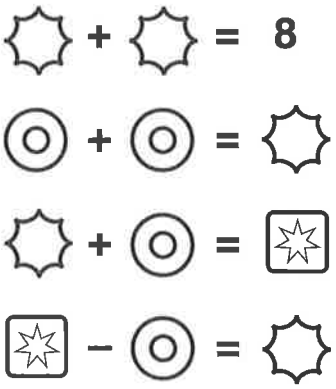

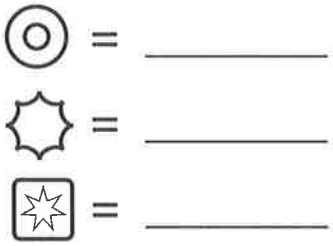

2.

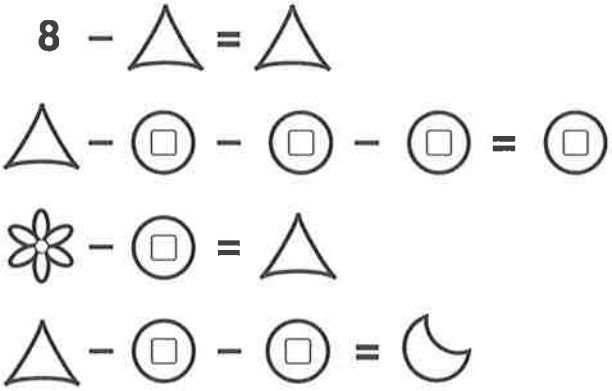

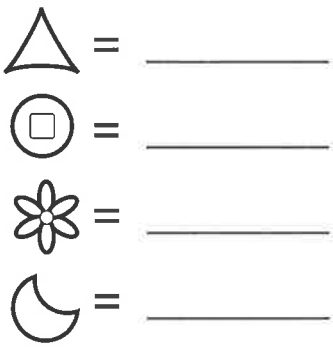

3.

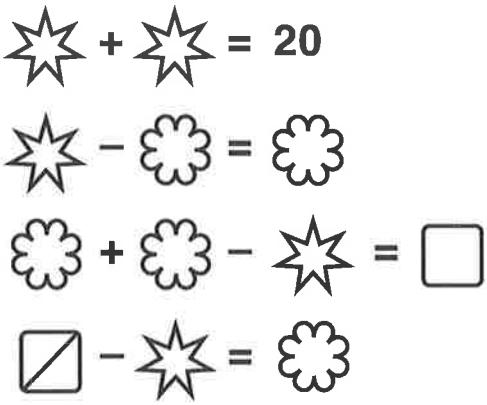

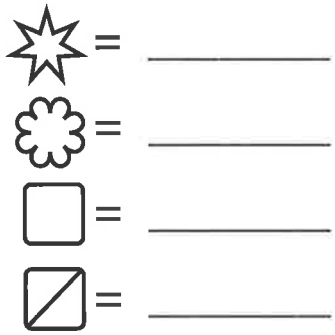

4.

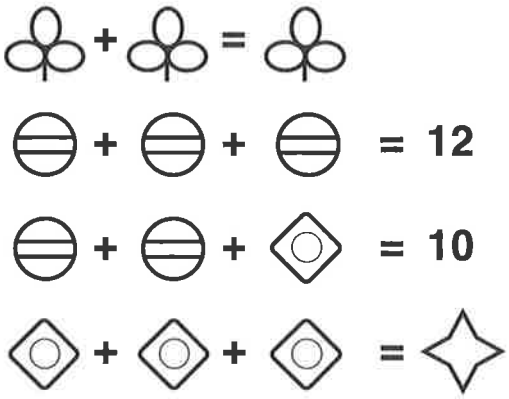

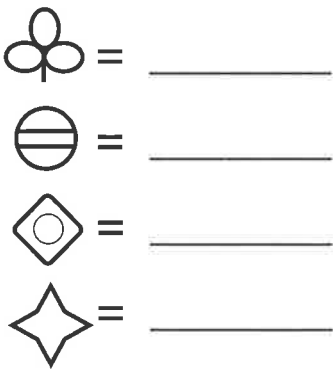

verdeel het geld eerlijk.

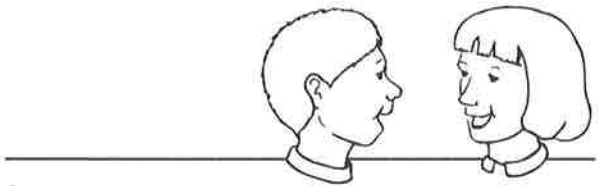

1.

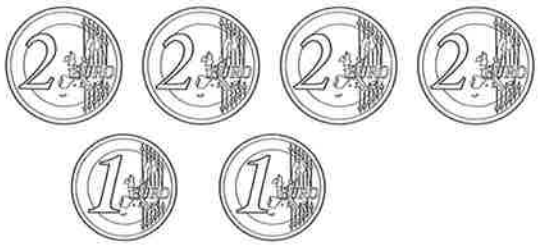

ieder krijgt _____

2.

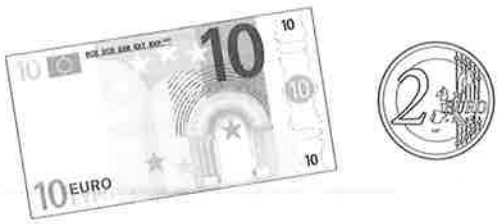

ieder krijgt _____

3.

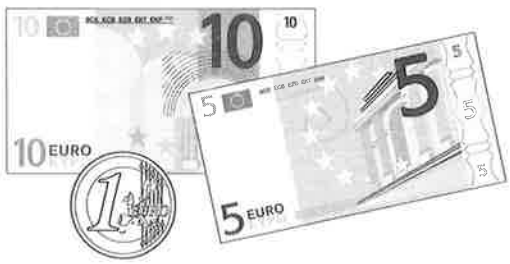

ieder krijgt _____

4.

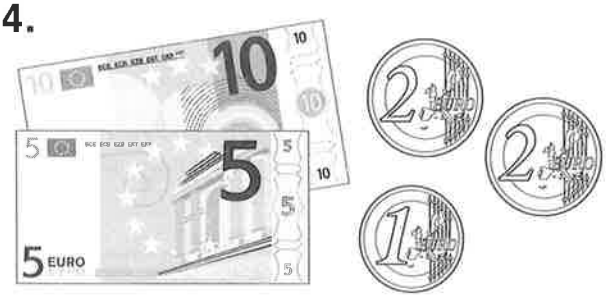

ieder krijgt _____

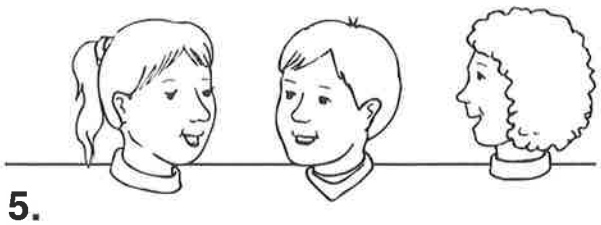

5.

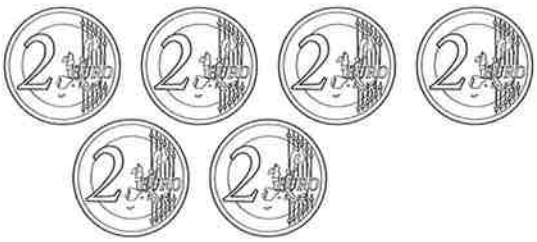

ieder krijgt _____

6.

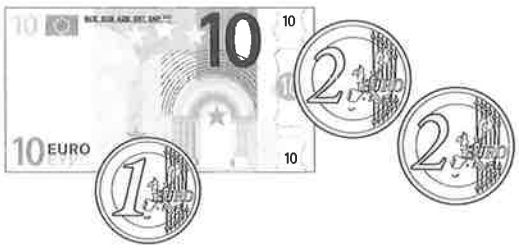

ieder krijgt _____

7.

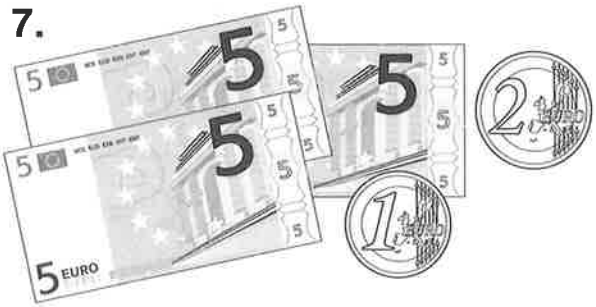

ieder krijgt _____

8.

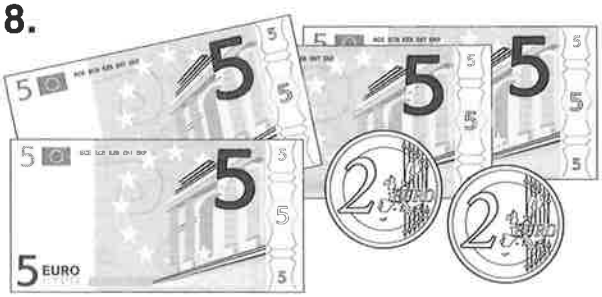

ieder krijgt _____

tel de getallen met de stippen op. kleur het getal dat je nog nodig hebt.

1. samen **13**

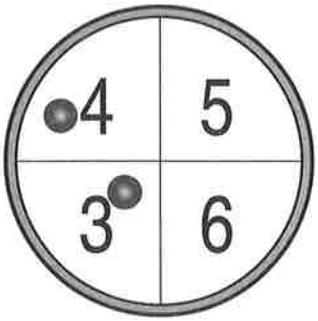

2. samen **14**

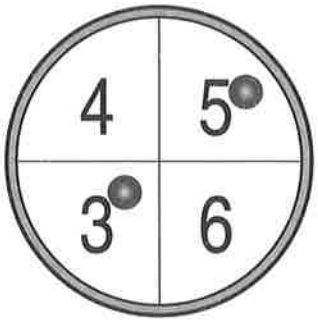

3. samen **14**

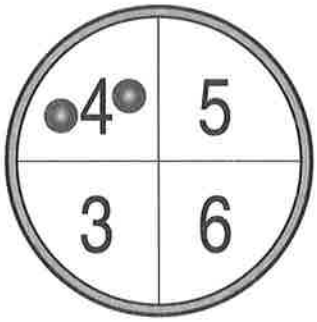

4. samen **15**

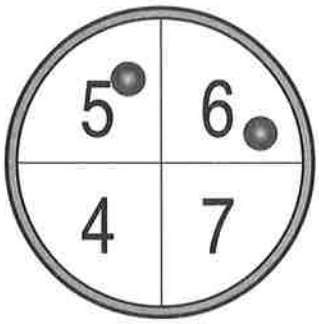

5. samen **15**

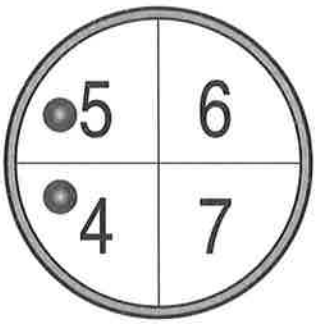

6. samen **16**

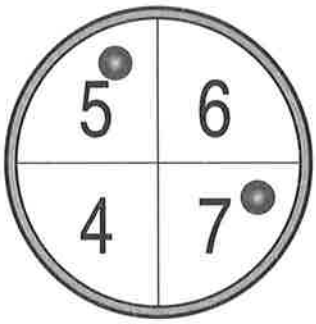

7. samen **16**

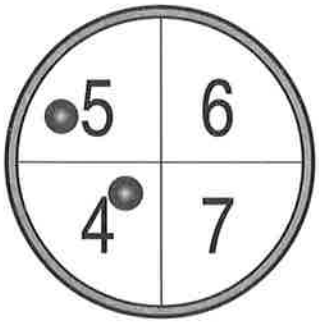

8. samen **17**

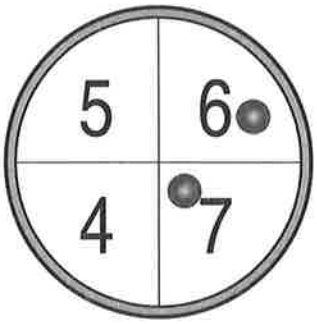

9. samen **17**

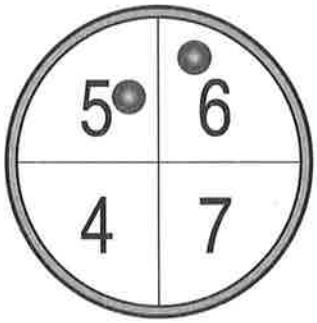

10. samen **18**

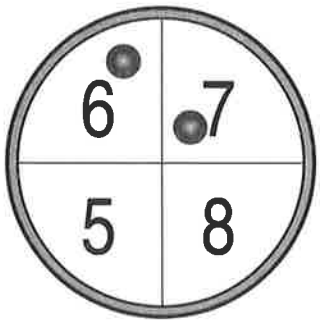

11. samen **19**

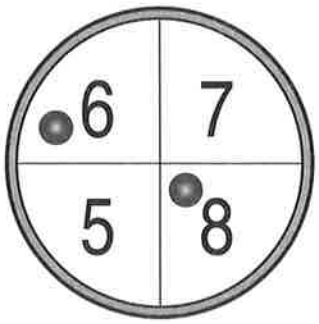

12. samen **20**

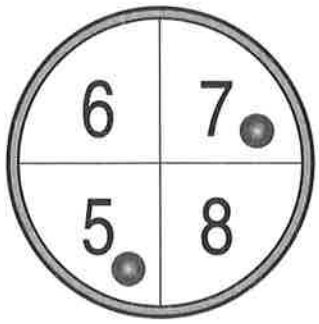

schrijf de goede nummers in de puzzelstukken.

1.

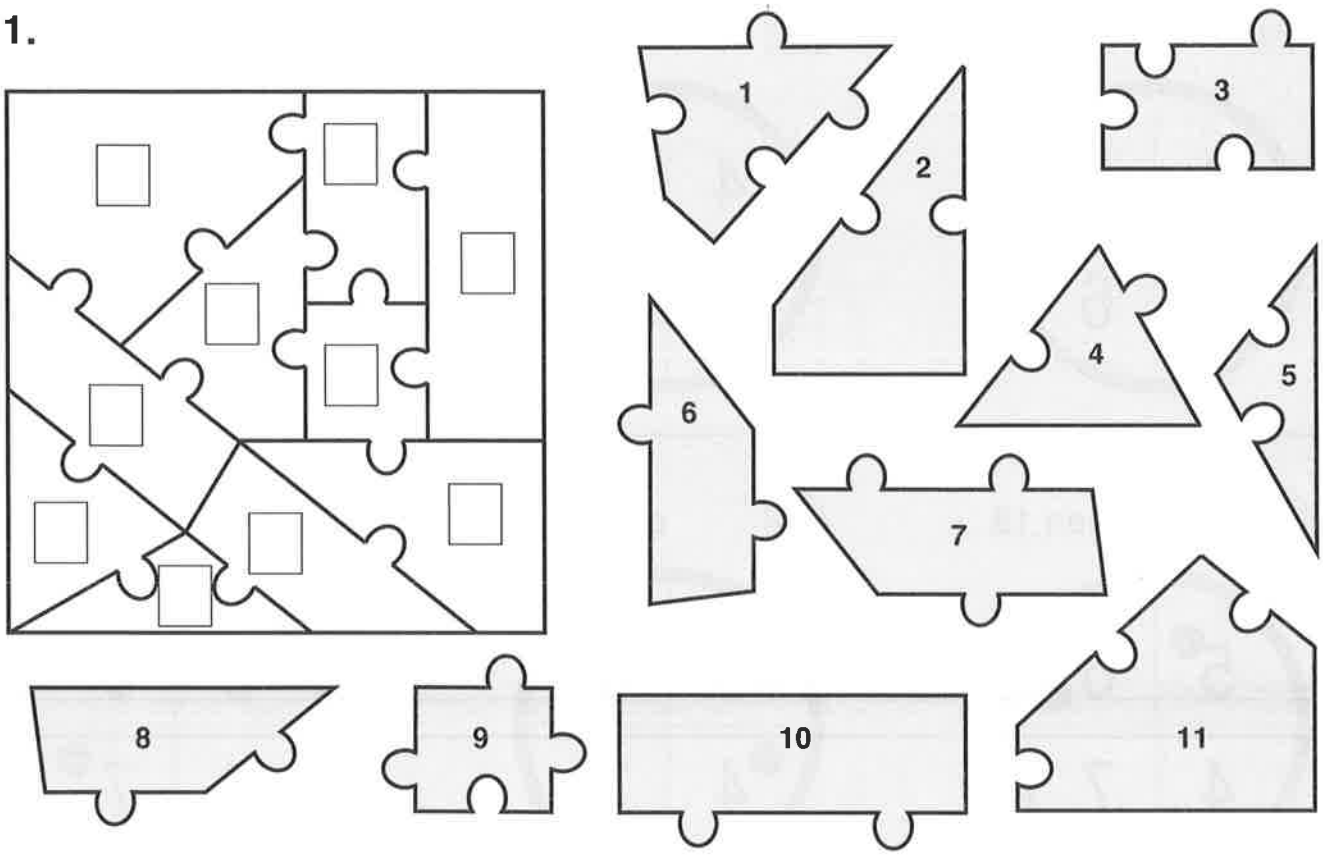

2.

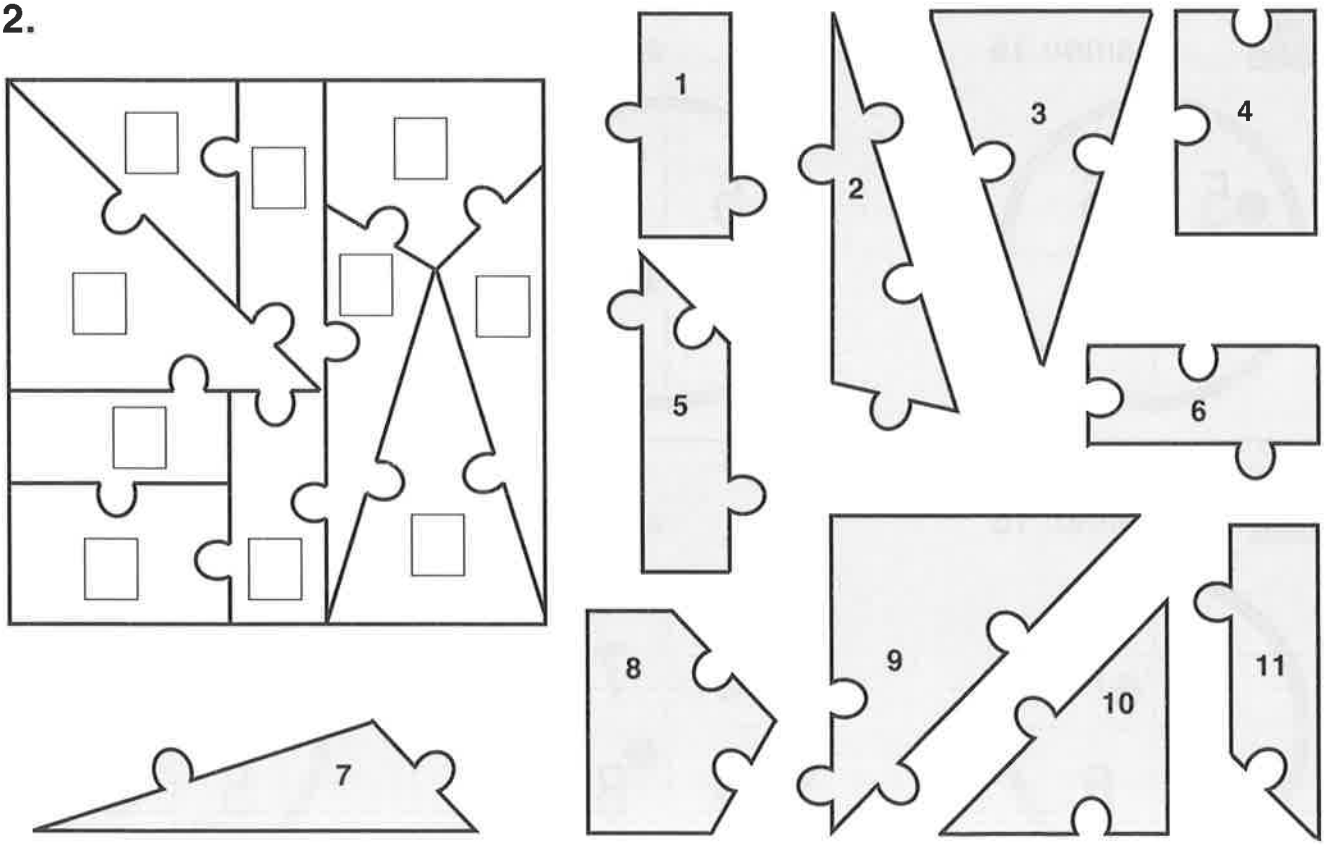